Tennessee Comprehensive Assessment Program

TCAP

Math

Grade 5 | Practice Test

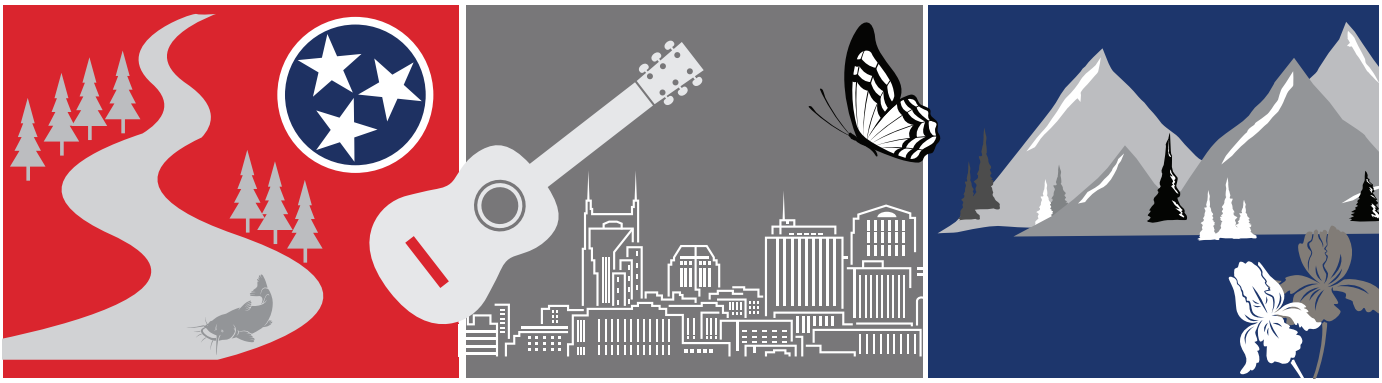

Please* PRINT *all information in the box.

Student Name: _____

Teacher Name: _____

School: _____

District: _____

All practice test items represent the appropriate grade level/content standards—however, the practice test may contain item types that no longer appear on the operational assessment.

Published under contract with the Tennessee Department of Education by Educational Testing Service (ETS), Princeton, NJ 08541. Copyright © 2019 by Tennessee Department of Education. All rights reserved. No part of this publication may be copied, reproduced, or distributed in any form or by any means, or stored in a database or retrieval system, without the prior express written consent of the Tennessee Department of Education.

TCAP Math Reference Sheet—Grade 5

1 yard = 3 feet
1 mile = 1,760 yards
1 mile = 5,280 feet
1 kilometer = 1,000 meters

1 pound = 16 ounces
1 ton = 2,000 pounds
1 kilogram = 1,000 grams

1 cup = 8 fluid ounces
1 pint = 2 cups
1 quart = 2 pints
1 gallon = 4 quarts
1 liter = 1,000 milliliters

No test material on this page

Directions

This test has Subpart 1, Subpart 2, and Subpart 3. Each subpart contains various types of assessment questions. The following sample shows a type of question used.

You MAY NOT use a calculator in Subpart 1 of this test.

Sample A: Written response (fill in the blank)

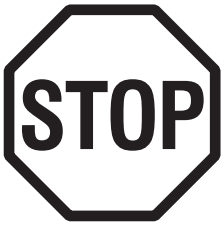

A rectangular prism has the following dimensions.

- length 5 inches
- width 4 inches
- height 1 inch

What is the volume, in cubic inches, of the prism?

Enter your answer in the space provided.

Do not go on to the next page until told to do so.

No test material on this page

No test material on this page

1 What is $3\frac{1}{8} + \frac{3}{4}$?

Enter your answer in the space provided.

2 What is the value of 217×33?

Enter your answer in the space provided.

3 There are 4 ropes. Each one is $3\frac{1}{4}$ feet long.

Select the **three** expressions that would give the total length of all the ropes.

A. $3\frac{1}{4}+3\frac{1}{4}+3\frac{1}{4}+3\frac{1}{4}$

B. $4\times\frac{13}{4}$

C. $\frac{1}{4}\times3\frac{1}{4}$

D. $\frac{12}{4}+\frac{12}{4}+\frac{12}{4}+\frac{12}{4}$

E. $\frac{13}{4}+\frac{13}{4}+\frac{13}{4}+\frac{13}{4}$

4 What is the value of the digit 7 when 2.7 is multiplied by 10^2?

M. 0.007

P. 0.07

R. 7

S. 70

5 What is the value of 384 ÷ 16?

A. 64

B. 38

C. 24

D. 23

6 What is $1\frac{3}{8} - \frac{3}{4}$?

Enter your answer in the space provided.

7

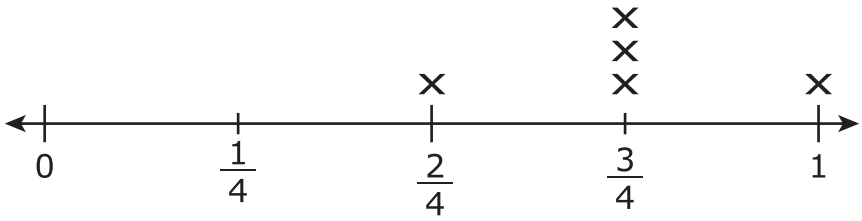

The line plot shows the distance, in miles, that Jenny walked on 5 different days.

Distance Jenny Walks

Miles

What is the total distance Jenny walked, in miles?

Enter your answer in the space provided.

8 What is the sum of 42.6 + 0.45 + 30.22?

Enter your answer in the space provided.

9 Evaluate the expression.

$$64 \div (15 - 5 + 12 \div 2) + 9 \times 2 - 1$$

Enter your answer in the space provided.

10

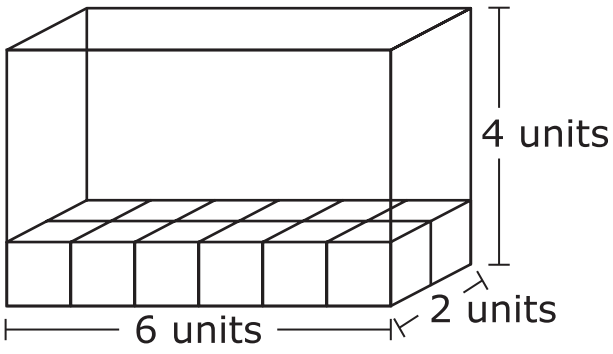

Jose is packing cube-shaped blocks in the box shown.

Which **two** expressions could be used to calculate the volume of the box, in cubic units?

M. 6×2

P. 12×2

R. 12×4

S. $6 + 2 + 4$

T. $6 \times 2 \times 4$

11 Select the **three** numbers with values **less than** "twelve and thirteen hundredths."

A. twelve and one hundred forty-six thousandths

B. twelve and twenty-five thousandths

C. twelve and five tenths

D. 12.103

E. 12.072

12 What is 2.078 rounded to the hundredths place?

M. 2.10

P. 2.08

R. 2.07

S. 2.00

STOP

This is the end of Subpart 1 of the Math Practice Test.
Do not go on to the next page until told to do so.

No test material on this page

Directions

Subpart 2 of this test contains various types of assessment questions. The following sample shows a type of question used.

You MAY use a calculator in Subpart 2 of this test.

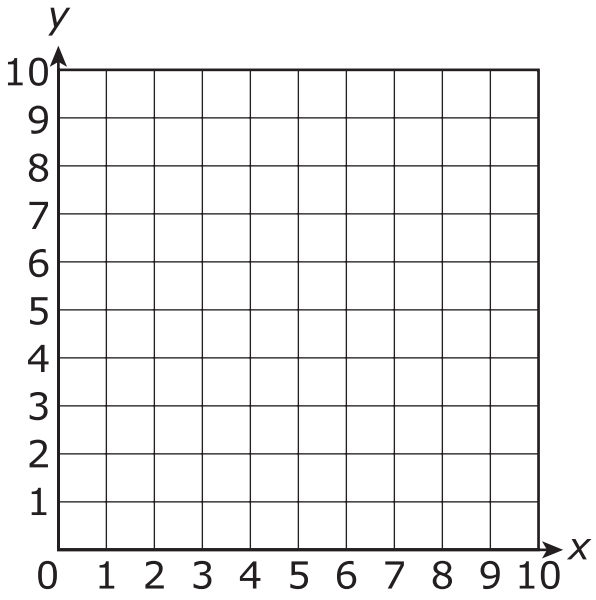

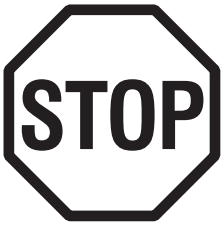

Sample B: Graphing

Draw a right triangle with one vertex at (4, 2) on the following grid.

Do not go on to the next page until told to do so.

No test material on this page

13 Carol has $8\frac{3}{4}$ yards of material. She needs to use $\frac{1}{3}$ of the material to make a dress. How many yards of material will she need to make the dress?

Enter your answer in the space provided.

14

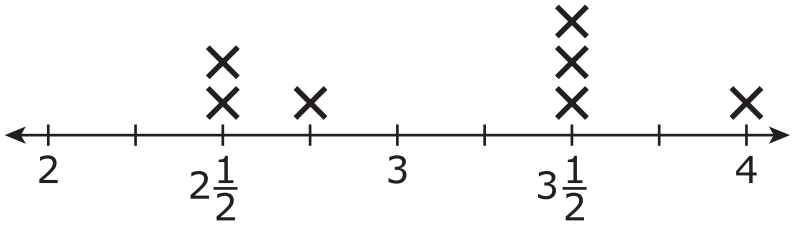

The amounts of candy sold to seven customers are recorded on the line plot.

Candy Sold (in pounds)

What is the difference, in pounds, between the greatest amount and the least amount of candy sold?

A. $1\frac{1}{2}$

B. $1\frac{1}{4}$

C. 1

D. $\frac{3}{4}$

15 A rectangular container has a square base with an area of 25 square inches. The container has a height of 4 inches. What is the volume, in cubic inches, of the container?

Enter your answer in the space provided.

16 Sari had $\frac{3}{4}$ of a bag of pretzels. Her younger brother ate some, leaving her with $\frac{1}{8}$ of a bag.

What fraction of the bag did Sari's brother eat?

M. $\frac{4}{12}$

P. $\frac{2}{4}$

R. $\frac{5}{8}$

S. $\frac{7}{8}$

17 Suzan collected 560 milliliters of rainwater on Saturday. She collected 3.5 liters of rainwater on Sunday.

How many total milliliters of rainwater did Suzan collect on Saturday and Sunday?

A. 910

B. 4,060

C. 4,600

D. 9,100

18

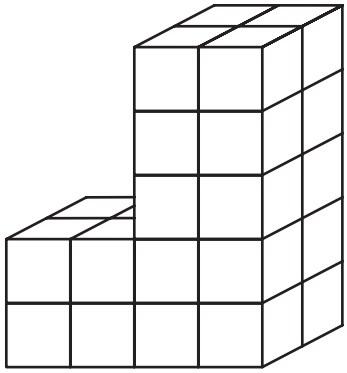

What is the volume of this figure?

M. 12 cubic units

P. 16 cubic units

R. 28 cubic units

S. 40 cubic units

19

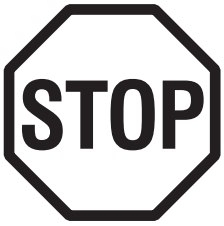

John is building a stage for a school play. The stage is $15\frac{1}{2}$ feet long and 20 feet wide. Select **all** options that represent the area of the stage, in square feet.

A. $\frac{31}{2} \times \frac{1}{20}$

B. $\frac{30}{2} \times 20$

C. $\frac{31}{2} \times 20$

D. 300

E. 310

This is the end of Subpart 2 of the Math Practice Test.
Do not go on to the next page until told to do so.

Directions

Subpart 3 of this test contains various types of assessment questions.

You MAY use a calculator in Subpart 3 of this test.

20 Which shape would **always** be considered a rhombus?

A. square

B. rectangle

C. quadrilateral

D. parallelogram

21 The first layer of a rectangular prism is packed with 15 unit cubes. There are no spaces or gaps between the cubes. The prism is 3 unit cubes tall.

Which expression represents the volume of the rectangular prism?

M. 15×3

P. $15 + 3$

R. $15 \times 3 \times 3$

S. $15 \times 15 \times 3$

22

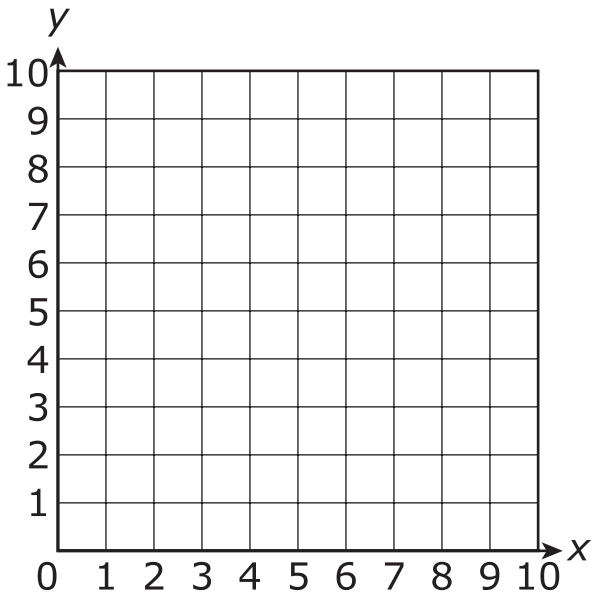

Graph the point (3,7) on the following coordinate grid.

23 There are 5 bags of jelly beans. Each bag is $\frac{7}{8}$ full. Which expression can be used to represent the total amount of full bags of jelly beans?

A. $7 \div (8 \times 5)$

B. $(5 \times 7) \div 8$

C. $8 \div (7 \times 5)$

D. $6 \times (7 \div 5)$

24 Which expression is the correct numerical form of the following statement?

"the quotient of 8 and 4, times 7, plus the difference of 38 and 15"

M. $7 \times (4 \div 8) - (38 + 15)$

P. $(4 \times 7) \div 8 + (38 - 15)$

R. $(8 \times 4) \div 7 - (38 + 15)$

S. $(8 \div 4) \times 7 + (38 - 15)$

25

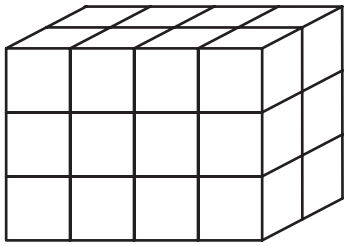

Laney put unit cubes together to make this rectangular prism.

Which **two** expressions can be used to determine the volume, in cubic units, of Laney's prism?

A. $4 + 3 + 2$

B. $6 + 8 + 12$

C. $8 + 8 + 8$

D. $4 \times 3 \times 2$

E. $6 \times 8 \times 12$

26 Mr. Brooks bought the amounts of clay listed for his class.

- 2.2 kilograms
- 1.5 kilograms
- 850 grams
- 700 grams

How many **grams** of clay did Mr. Brooks buy?

Enter your answer in the space provided.

27 Find the sum.

$$1\frac{1}{4} + \frac{5}{6}$$

Enter your answer in the space provided.

28 What is 473.69 rounded to the nearest whole number?

Enter your answer in the space provided.

29 A cup is filled with new, unsharpened pencils. The teacher sharpened $\frac{1}{4}$ of them. A student sharpened $\frac{2}{3}$ of them. What fraction of the pencils still needs to be sharpened?

M. $\frac{11}{12}$

P. $\frac{8}{12}$

R. $\frac{3}{12}$

S. $\frac{1}{12}$

STOP

This is the end of the test.

No test material on this page

Name: _____

Subpart 1 Practice Test Questions

1.

2.

3. Ⓐ Ⓑ Ⓒ Ⓓ Ⓔ (select **three**)

4. Ⓜ Ⓟ Ⓡ Ⓢ

5. Ⓐ Ⓑ Ⓒ Ⓓ

6.

7.

8.

9.

10. Ⓜ Ⓟ Ⓡ Ⓢ Ⓣ (select **two**)

11. Ⓐ Ⓑ Ⓒ Ⓓ Ⓔ (select **three**)

12. Ⓜ Ⓟ Ⓡ Ⓢ

ASSESSMENT MATERIAL
May only be reproduced for classroom use

Subpart 2 Practice Test Questions

13.

14. Ⓐ Ⓑ Ⓒ Ⓓ

15.

16. Ⓜ Ⓟ Ⓡ Ⓢ

17. Ⓐ Ⓑ Ⓒ Ⓓ

18. Ⓜ Ⓟ Ⓡ Ⓢ

19. Ⓐ Ⓑ Ⓒ Ⓓ Ⓔ (Select **all** that apply.)

Subpart 3 Practice Test Questions

20. Ⓐ Ⓑ Ⓒ Ⓓ

21. Ⓜ Ⓟ Ⓡ Ⓢ

22.

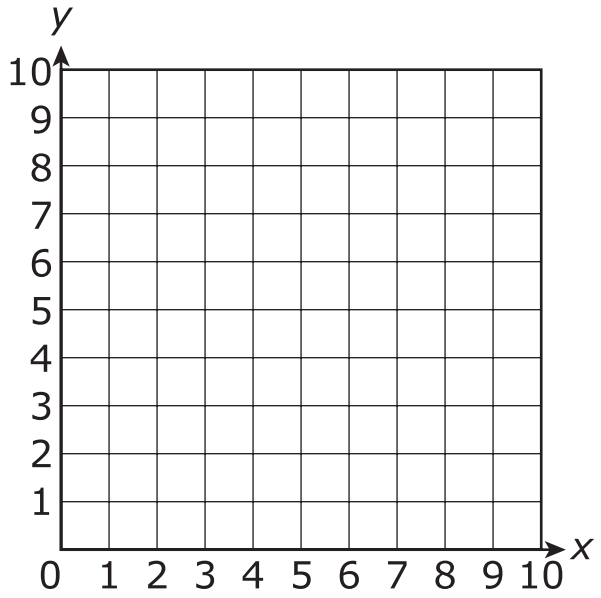

23. Ⓐ Ⓑ Ⓒ Ⓓ

24. Ⓜ Ⓟ Ⓡ Ⓢ

25. Ⓐ Ⓑ Ⓒ Ⓓ Ⓔ (select **two**)

26.

27.

28.

29. Ⓜ Ⓟ Ⓡ Ⓢ

STOP

No test material on this page

Subpart 1 Practice Test Questions

1. $3\frac{7}{8}$ or equivalent

2. 7161

3. ● ● Ⓒ Ⓓ ● (select **three**)

4. Ⓜ Ⓟ Ⓡ ●

5. Ⓐ Ⓑ ● Ⓓ

6. $\frac{5}{8}$ or equivalent

7. $3\frac{3}{4}$ or equivalent

8. 73.27

9. 21

10. Ⓜ Ⓟ ● Ⓢ ● (select **two**)

11. Ⓐ ● Ⓒ ● ● (select **three**)

12. Ⓜ ● Ⓡ Ⓢ

Subpart 2 Practice Test Questions

13. $2\frac{11}{12}$ or equivalent

14. ● Ⓑ Ⓒ Ⓓ

15. 100

16. Ⓜ Ⓟ ● Ⓢ

17. Ⓐ ● Ⓒ Ⓓ

18. Ⓜ Ⓟ ● Ⓢ

19. Ⓐ Ⓑ ● Ⓓ ● (Select **all** that apply.)

Subpart 3 Practice Test Questions

20. ● Ⓑ Ⓒ Ⓓ

21. ● Ⓟ Ⓡ Ⓢ

22.

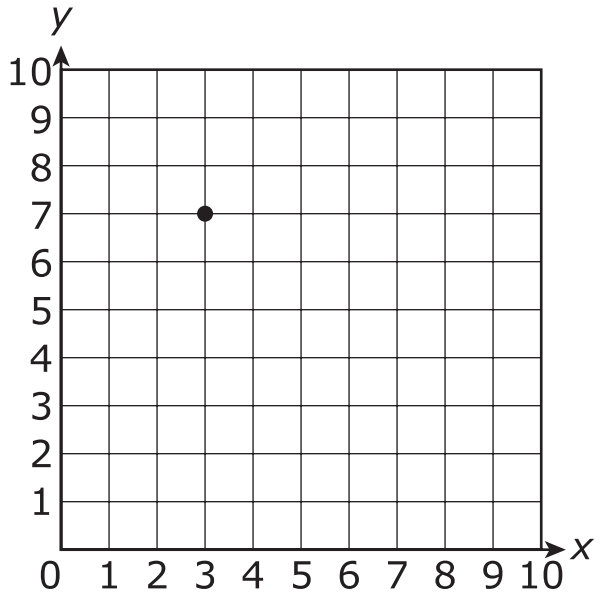

23. Ⓐ ● Ⓒ Ⓓ

24. Ⓜ Ⓟ Ⓡ ●

25. Ⓐ Ⓑ ● ● Ⓔ (select **two**)

26.

5250

27.

$\frac{25}{12}$ or equivalent

28.

474

29. Ⓜ Ⓟ Ⓡ ●

TN Department of Education

TNReady Practice Test Standards Alignment and Key – Grade 5

Subpart 1	Key	Standard
1	$3\frac{7}{8}$ or equivalent	5.NF.A.1
2	7161	5.NBT.B.5
3	A, B, E	5.NF.B.6
4	S	5.NBT.A.2
5	C	5.NBT.B.6
6	$\frac{5}{8}$ or equivalent	5.NF.A.1
7	$3\frac{3}{4}$ or equivalent	5.MD.B.2
8	73.27	5.NBT.B.7
9	21	5.OA.A.1
10	R and T	5.MD.C.5a
11	B, D, E	5.NBT.A.3
12	P	5.NBT.A.4
Subpart 2		
13	$2\frac{11}{12}$ or equivalent	5.NF.B.6
14	A	5.MD.B.2
15	100	5.MD.C.5b
16	R	5.NF.A.2
17	B	5.MD.A.1
18	R	5.MD.C.5c
19	C, E	5.NF.B.6
Subpart 3		
20	A	5.G.B.3
21	M	5.MD.C.5a
22	point plotted at (3, 7)	5.G.A.1
23	B	5.NF.B.4a
24	S	5.OA.A.2
25	C, D	5.MD.C.5
26	5250	5.MD.A.1
27	$\frac{25}{12}$ or equivalent	5.NF.A.1
28	474	5.NBT.A.4
29	S	5.NF.A.2

ASSESSMENT MATERIAL
May only be reproduced for classroom use

No test material on this page

No test material on this page

No test material on this page

Tennessee Comprehensive Assessment Program TCAP
Math
Grade 5 | Practice Test

TN Department of Education